Name …….. Date ……..

Elapsed Time.

Draw and write the times to show 1 hour earlier and 1 hour later than the time shown on the clock in the middle.

2 o' clock

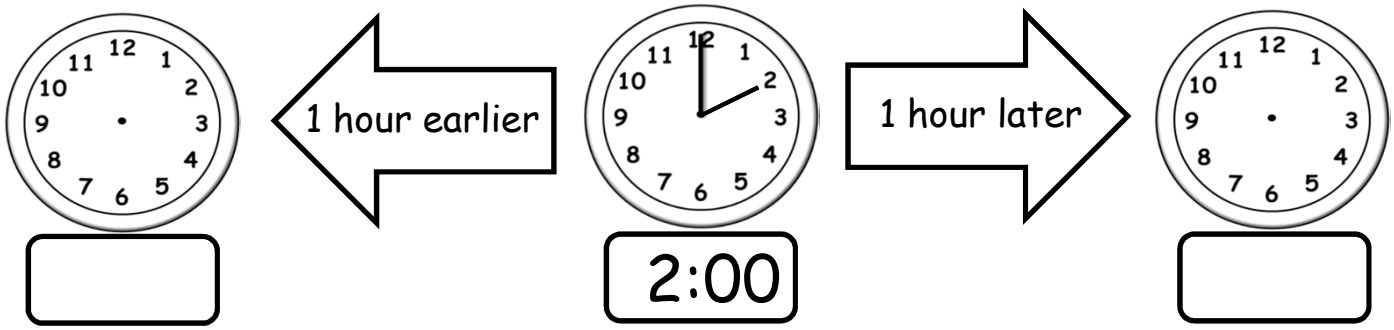

…… …….

4 o' clock

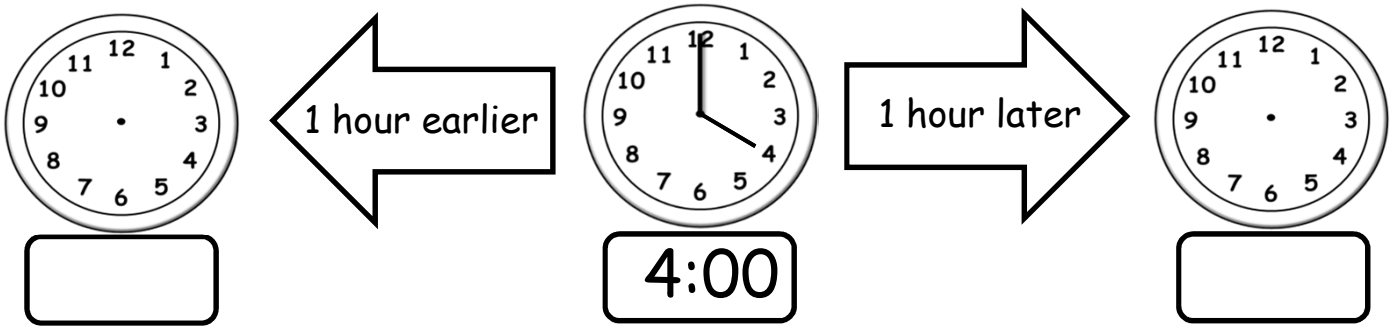

…… …….

7 o' clock

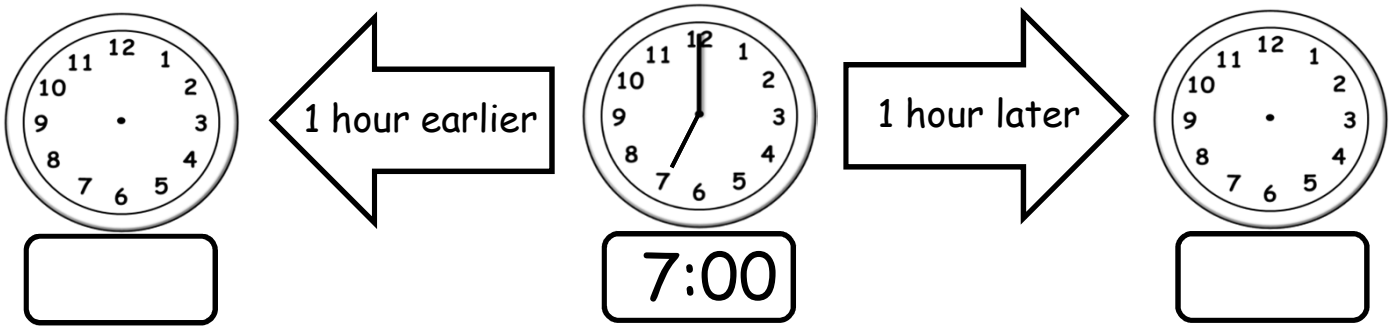

…… …….

10 o' clock

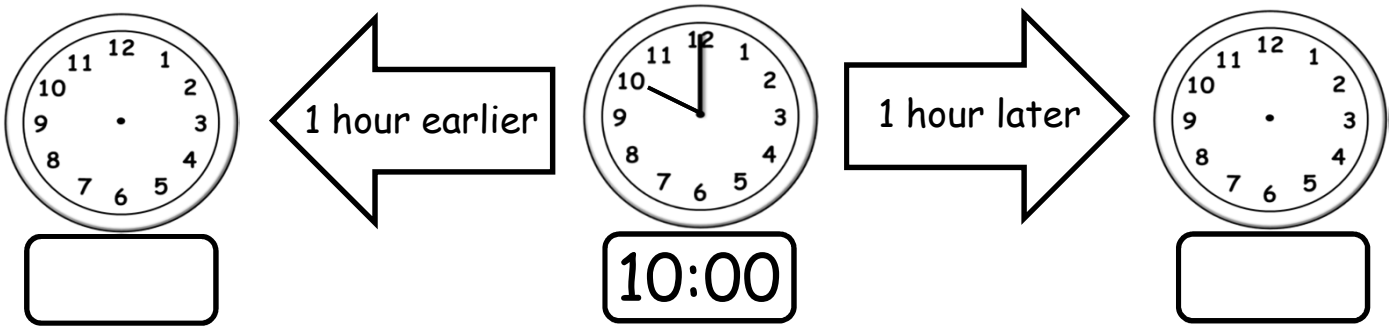

…… …….

©All Things Maths www.allthingsmaths.co.uk

Name …….. Date ……..

Elapsed Time.

Draw and write the times to show 1 hour earlier and 1 hour later than the time shown on the clock in the middle.

3 o' clock

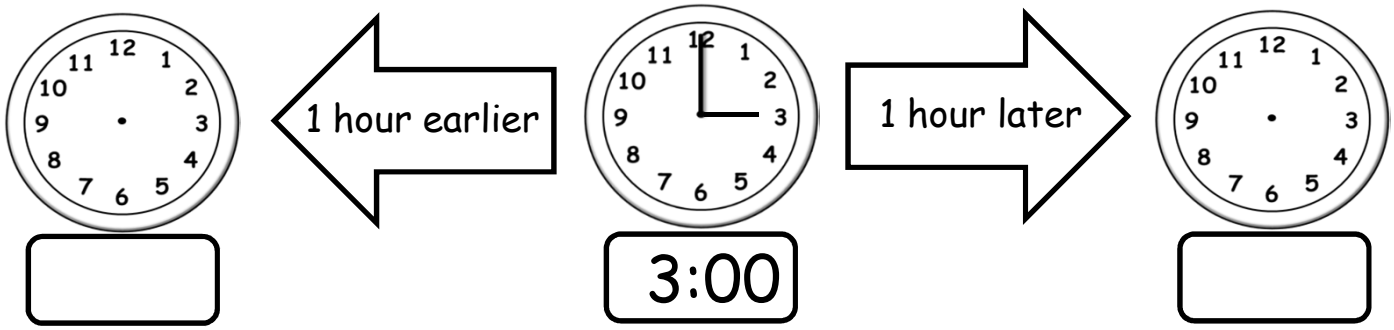

…… …….

6 o' clock

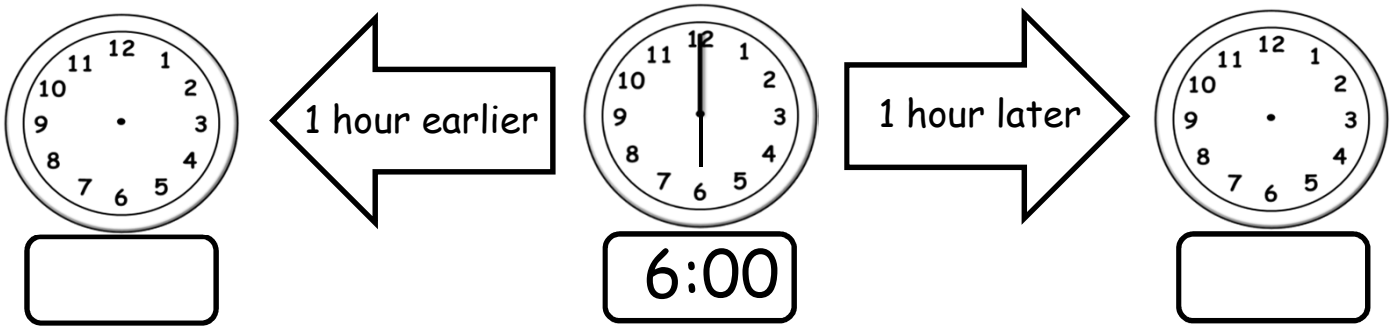

…… …….

8 o' clock

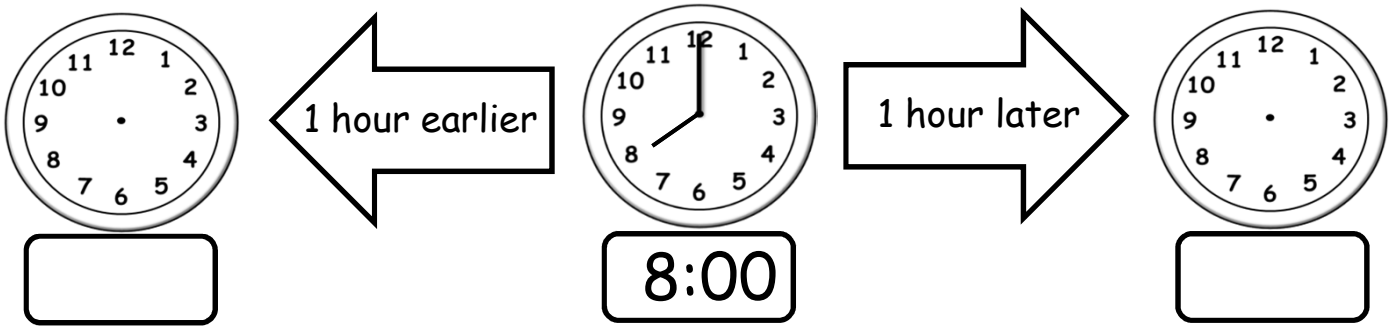

…… …….

11 o' clock

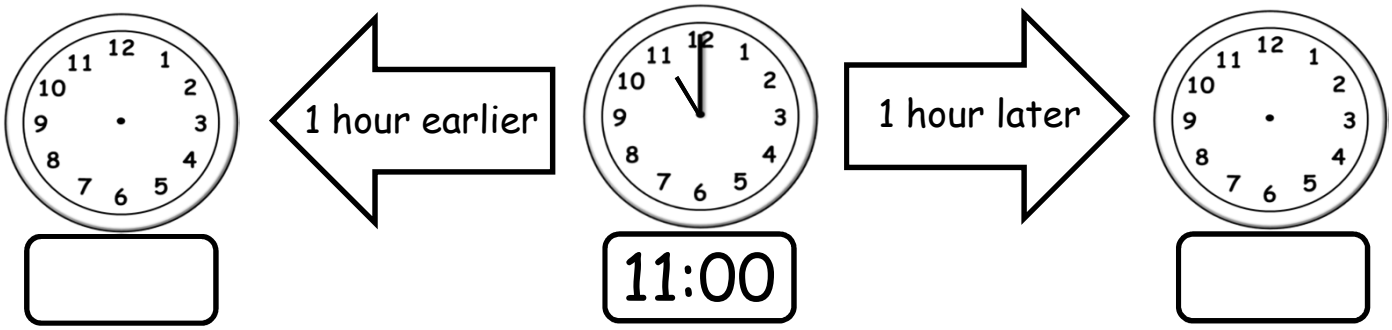

…… …….

©All Things Maths www.allthingsmaths.co.uk

Name ……. Date …….

Elapsed Time.

Draw and write the times to show 1 hour earlier and 1 hour later than the time shown on the clock in the middle.

half past 1

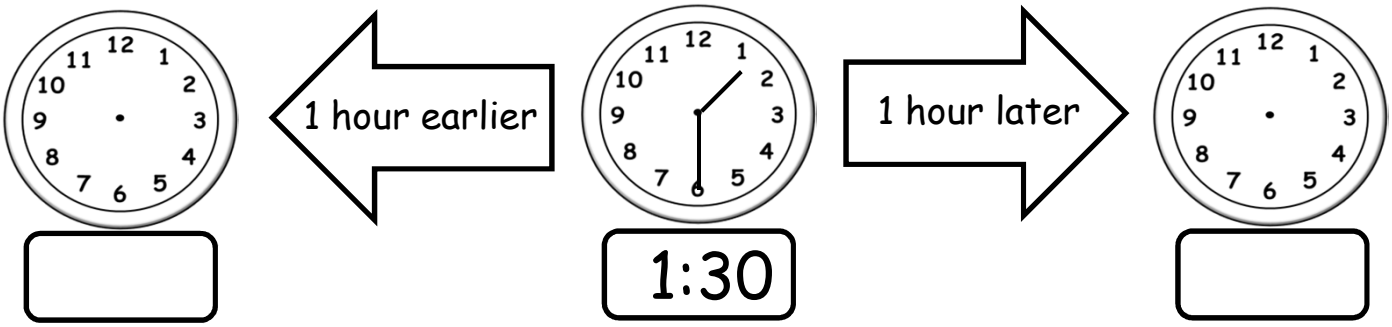

…… …….

half past 3

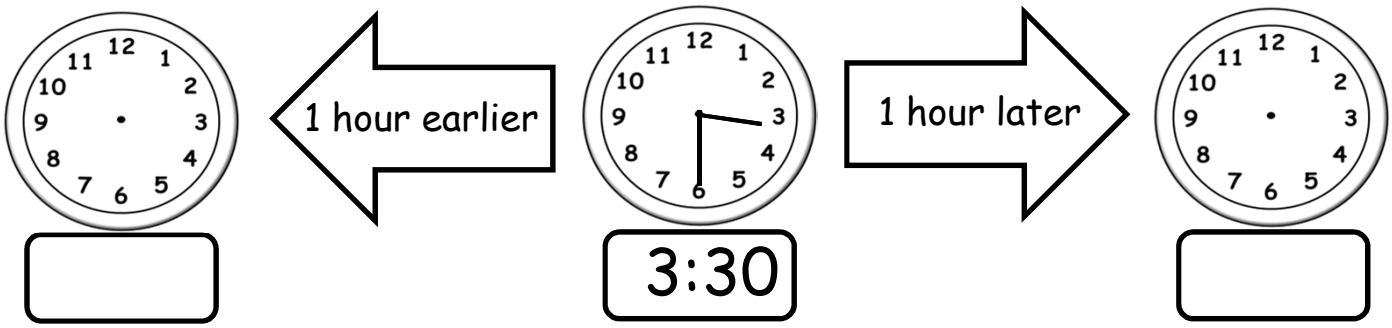

…… …….

half past 9

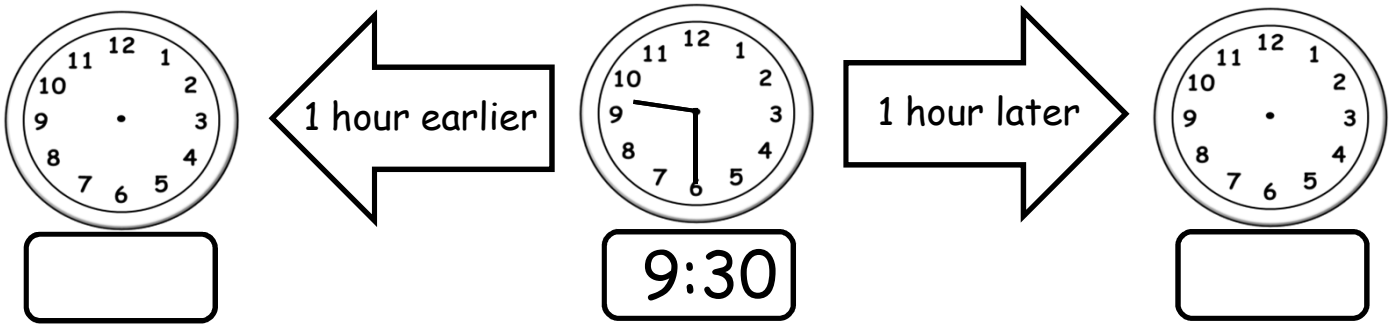

…… …….

half past 12

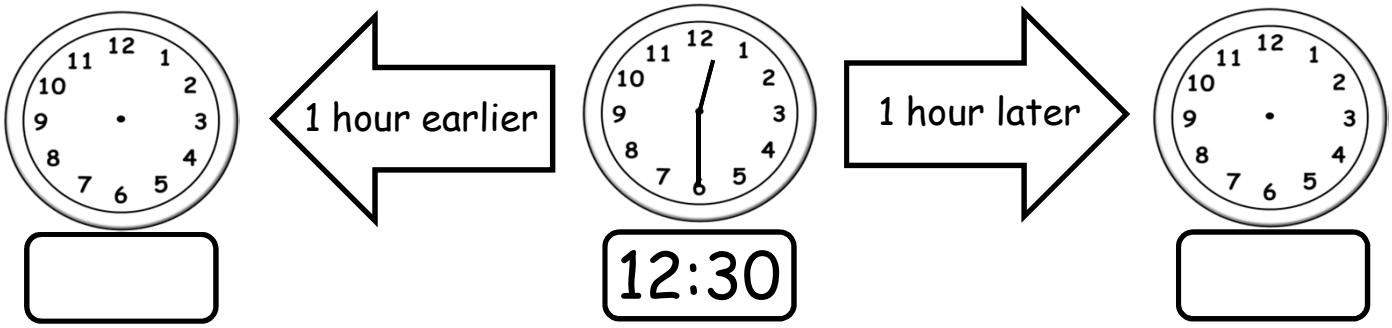

…… …….

©All Things Maths www.allthingsmaths.co.uk

Name ……. Date …….

Elapsed Time.

Draw and write the times to show 1 hour earlier and 1 hour later than the time shown on the clock in the middle.

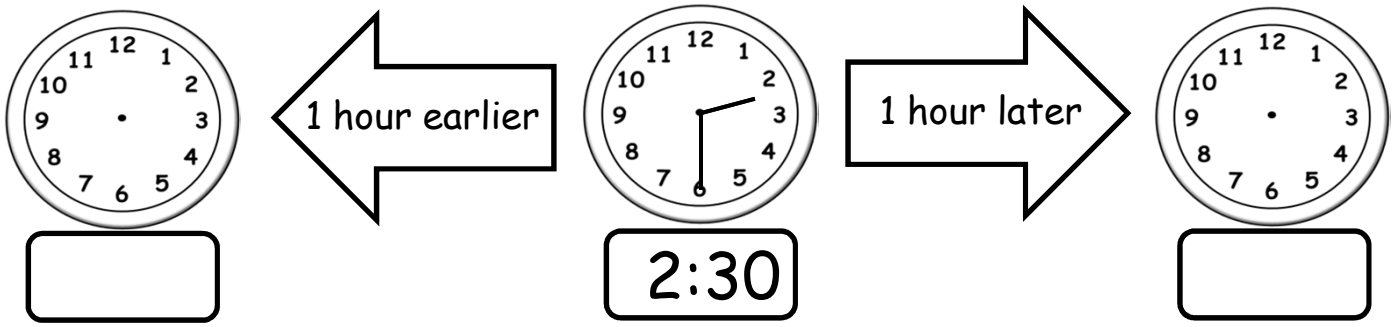

half past 2

…… …….

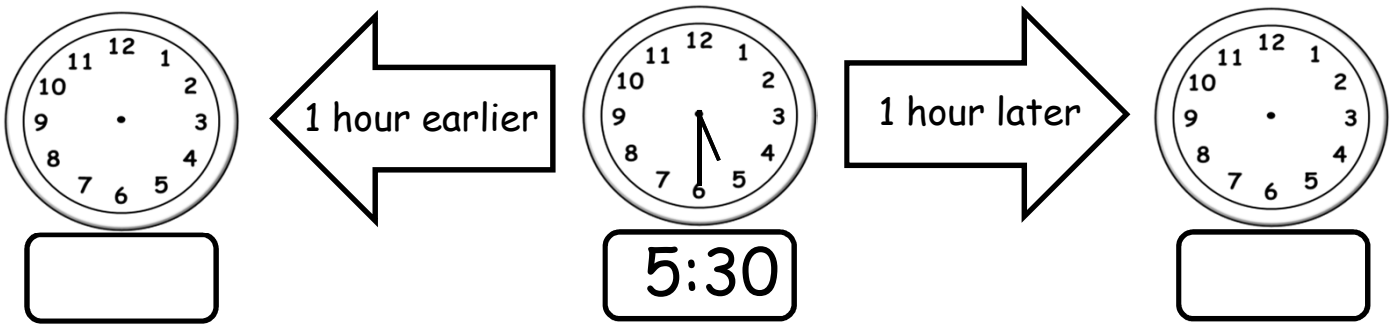

half past 5

…… …….

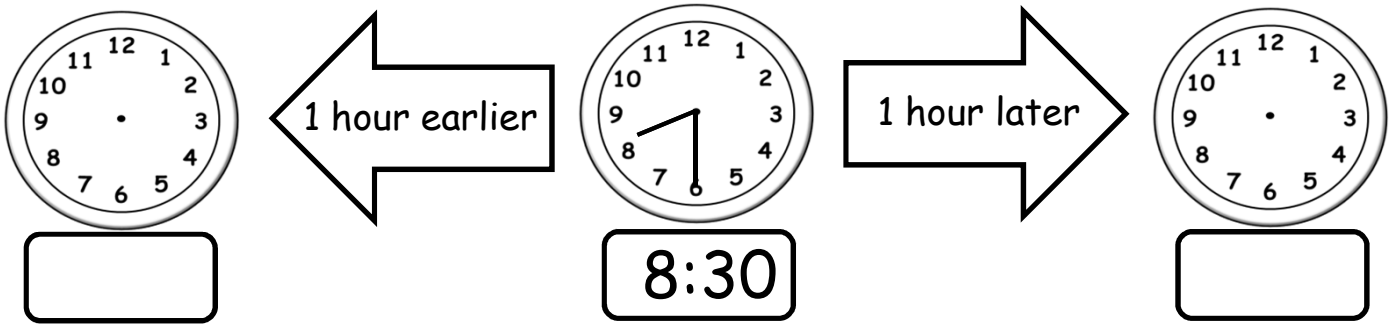

half past 8

…… …….

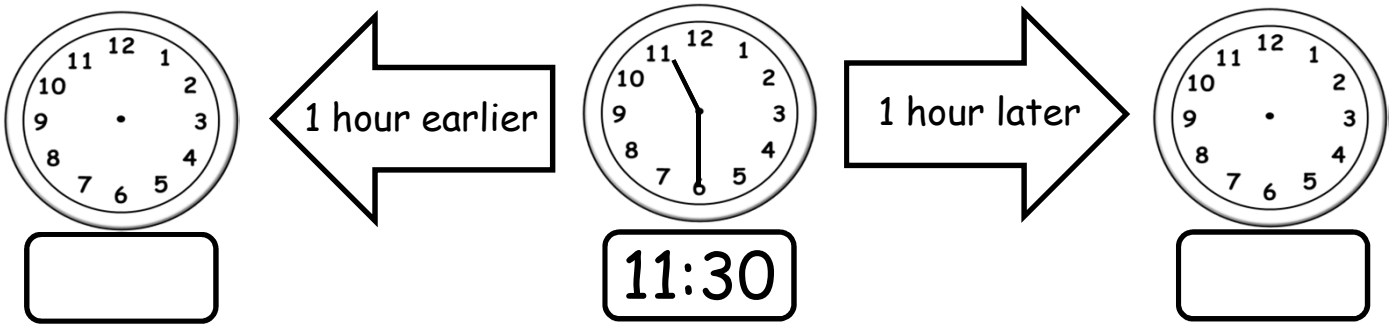

half past 11

…… …….

©All Things Maths www.allthingsmaths.co.uk

Name …….. Date ……..

Elapsed Time.

Draw and write the times to show 1 hour earlier and 1 hour later than the time shown on the clock in the middle.

5 o' clock

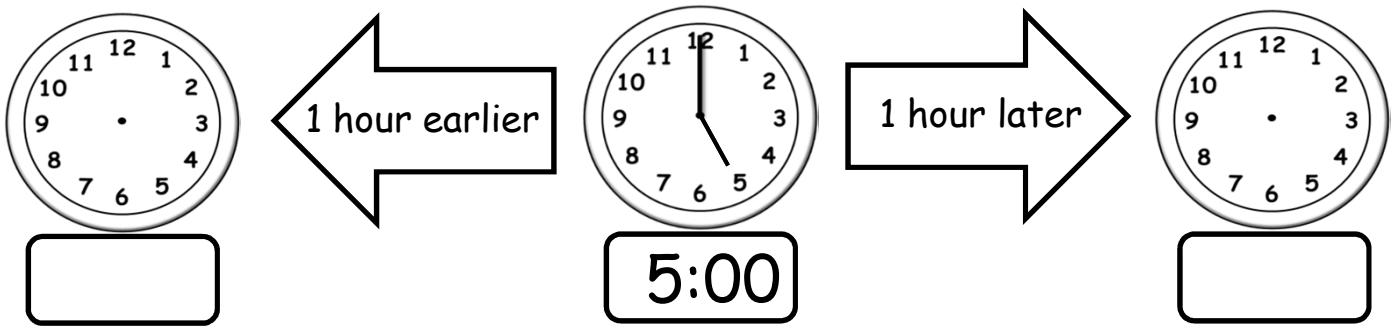

…… …….

half past 4

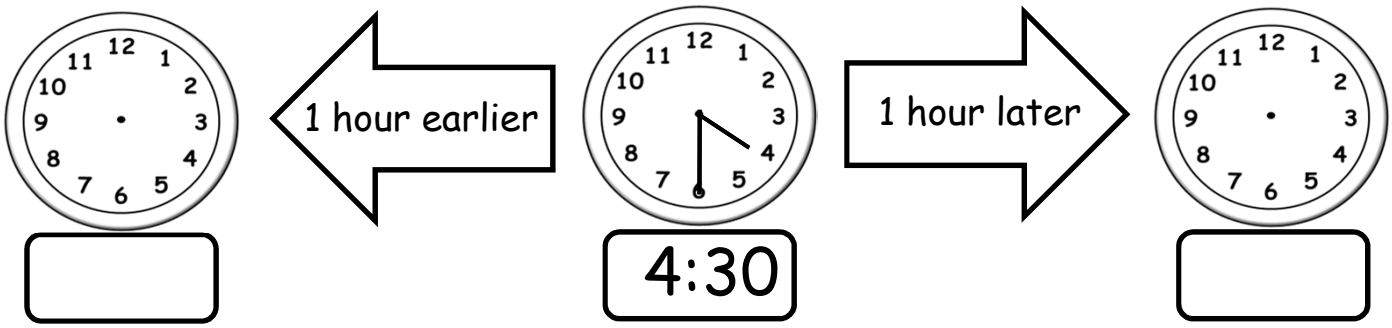

…… …….

half past 7

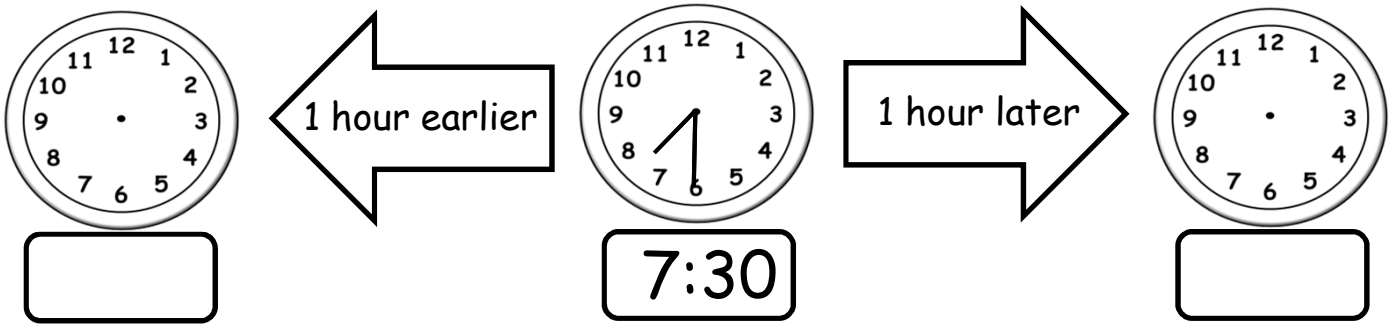

…… …….

12 o' clock

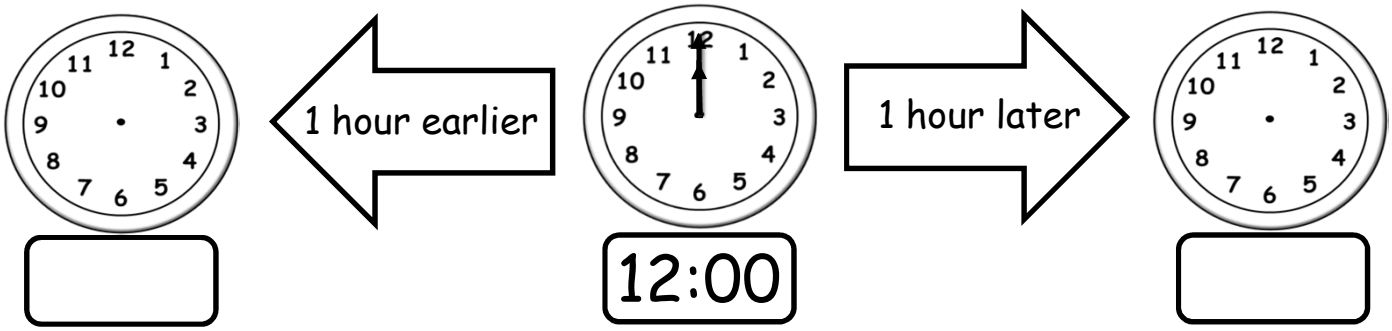

…… …….

©All Things Maths www.allthingsmaths.co.uk

Name ……. Date …….

Elapsed Time.

Draw and write the times to show 1 hour earlier and 1 hour later than the time shown on the clock in the middle.

1 o' clock

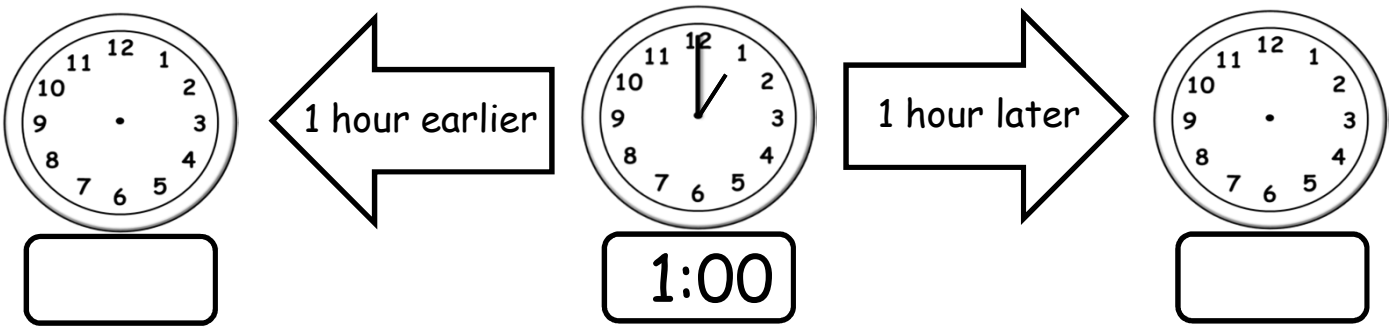

…… …….

half past 6

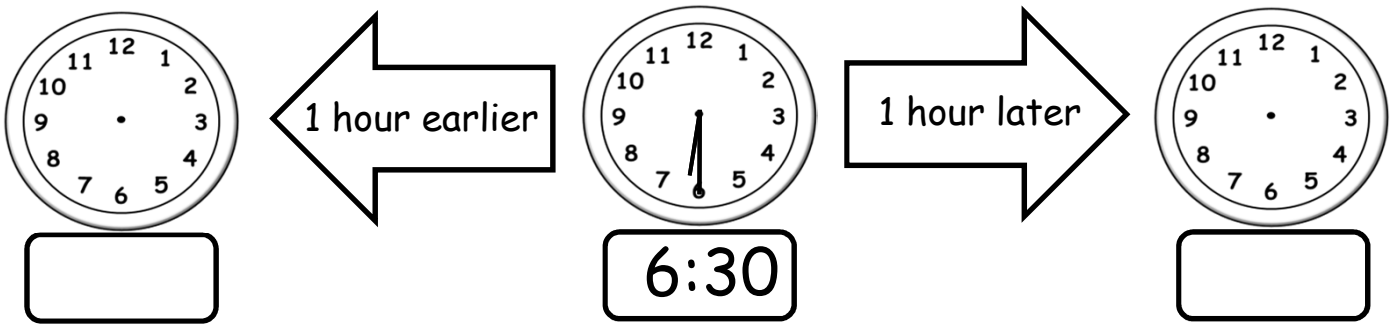

…… …….

half past 10

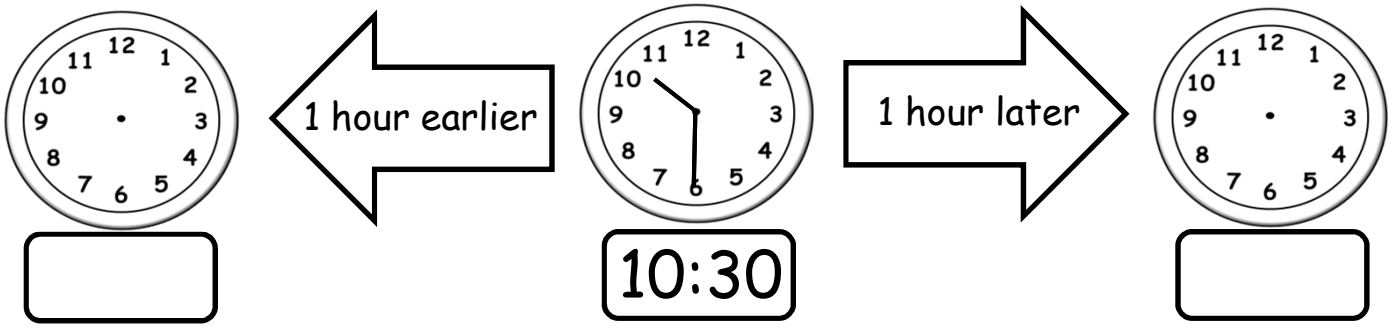

…… …….

9 o' clock

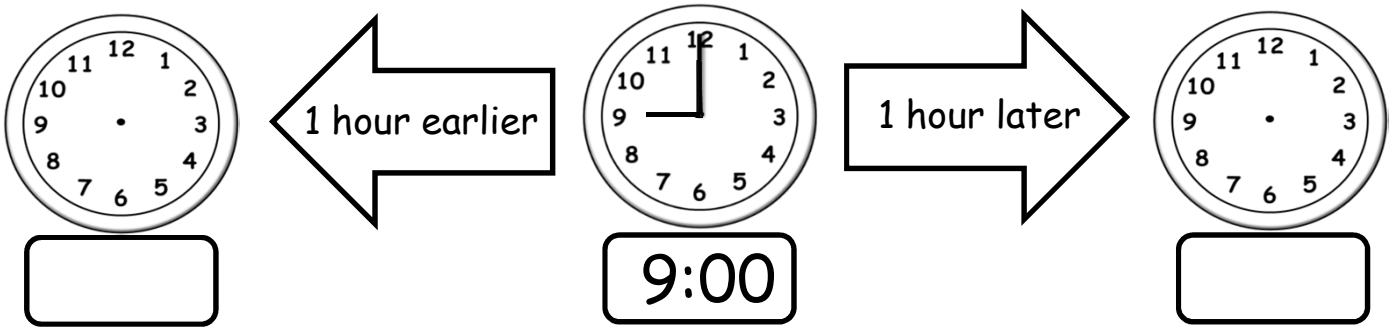

…… …….

©All Things Maths www.allthingsmaths.co.uk