Name: ..... Date: .....

Giving Change.

Work out how much change you will be given if you pay for each of the following items with a 20p coin.

You buy ….	The change you will be given if you pay with 20p….
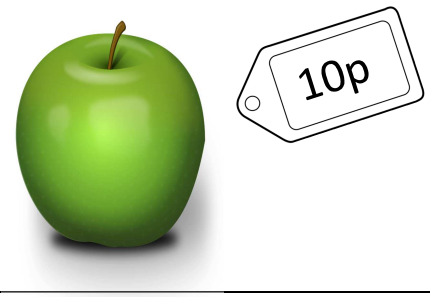	
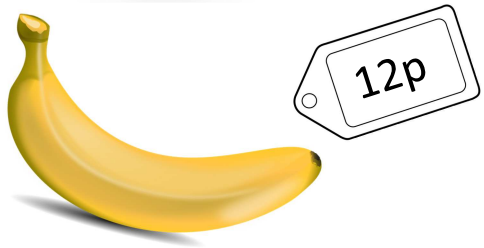	
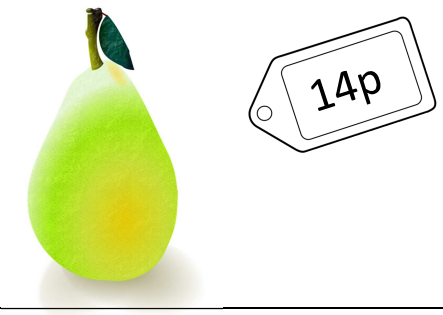	
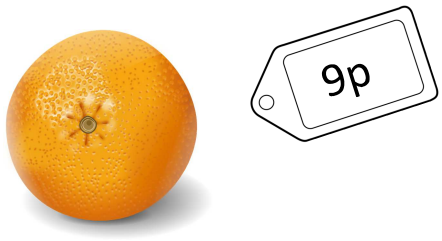	

©All Things Maths www.allthingsmaths.co.uk

Name: ..... Date: .....

Giving Change.

Work out how much change you will be given if you pay for each of the following items with a 50p coin.

You buy	The change you will be given if you pay with 50p....
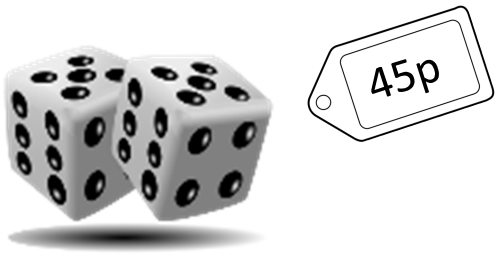	
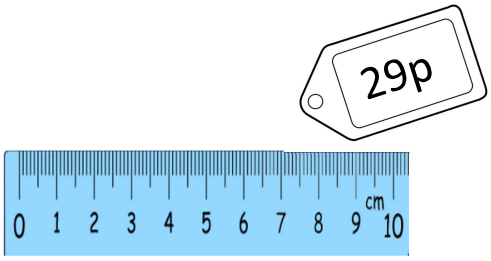	
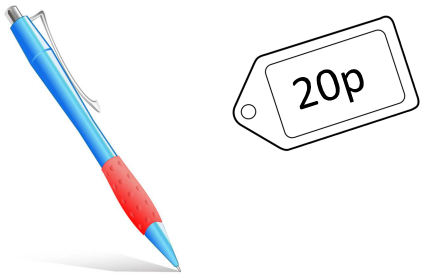	
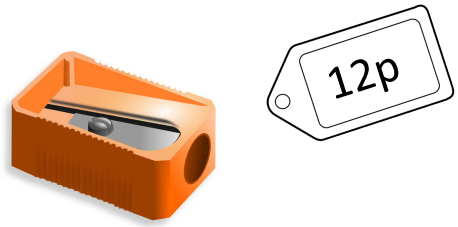	

©All Things Maths www.allthingsmaths.co.uk

Name: ..... Date: .....

Giving Change.

Work out how much change you will be given if you pay for each of the following items with a £1coin.

You buy	The change you will be given if you pay with £1.00....
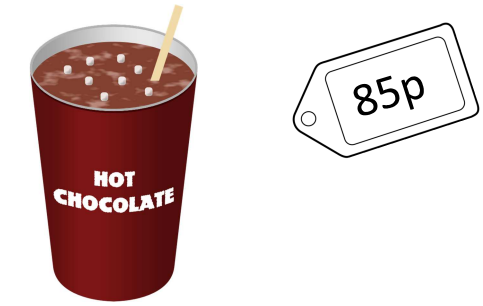	
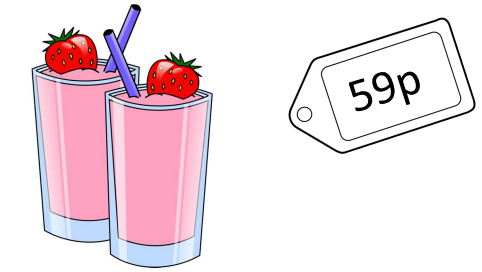	
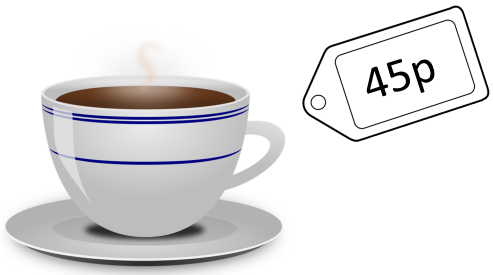	
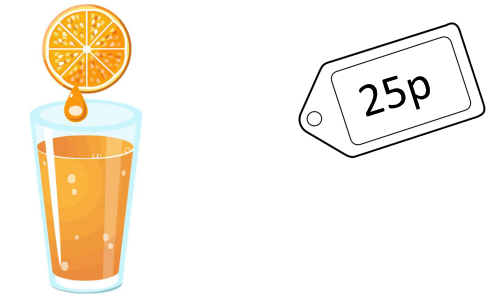	

©All Things Maths www.allthingsmaths.co.uk