Name: ..... **Date:** .....

Naming Angles.

Which of the following words describes the angles below?

acute right-angle obtuse

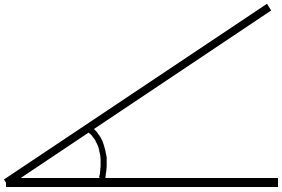 **acute**	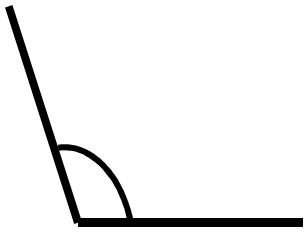	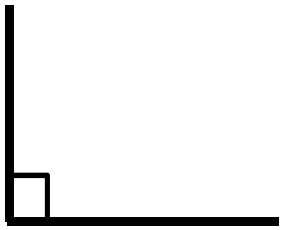 .....
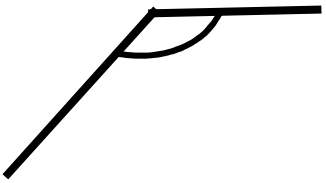	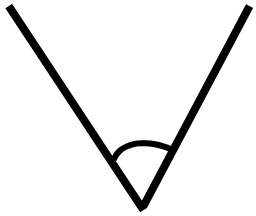	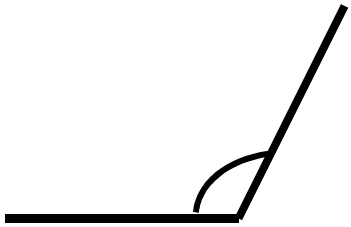 .....
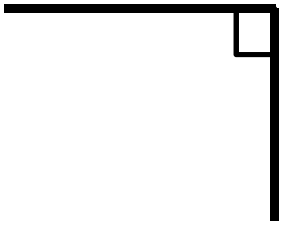	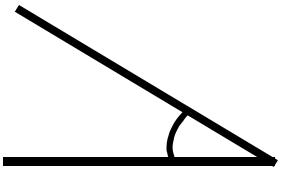	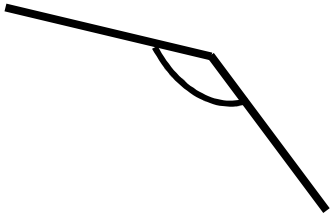 .....

©All Things Maths www.allthingsmaths.co.uk

Answers.

Naming Angles.

Which of the following words describes the angles below?

acute right-angle obtuse

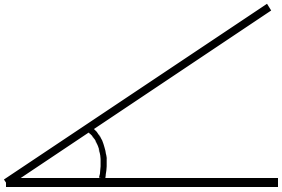 acute	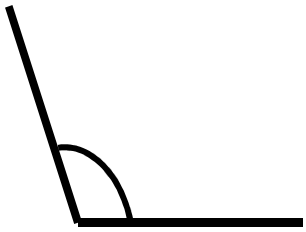 obtuse	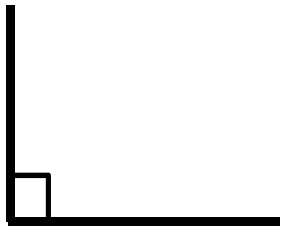 right-angle
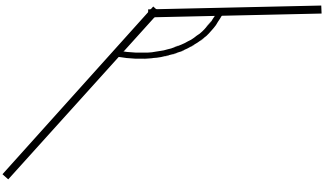 obtuse	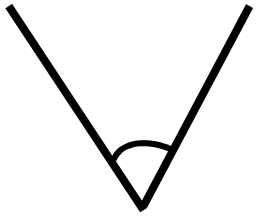 acute	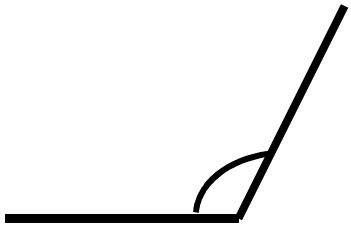 obtuse
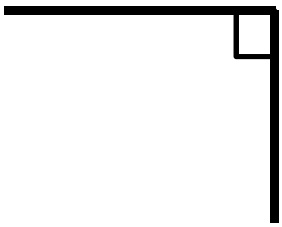 right-angle	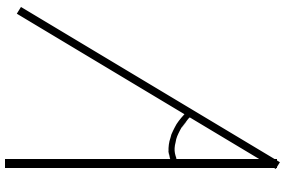 acute	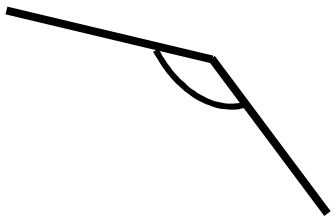 obtuse

©All Things Maths www.allthingsmaths.co.uk