




Name: .....


Date: .....

### Reading Scales (grams).


Read the weight on each of the following scales.




\_\_\_\_\_ g




\_\_\_\_\_ g



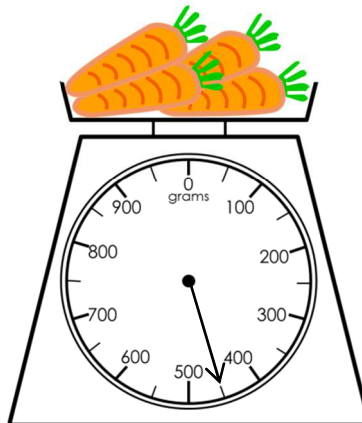
\_\_\_\_\_ g



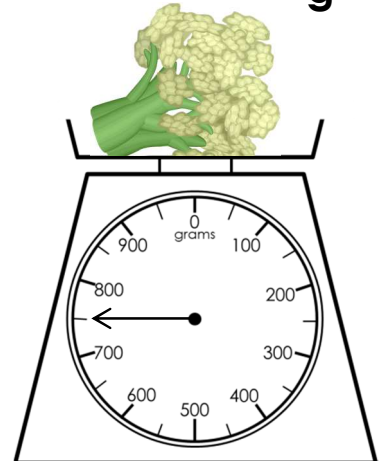
\_\_\_\_\_ g



\_\_\_\_\_ g



\_\_\_\_\_ g



\_\_\_\_\_ g

\_\_\_\_\_ g


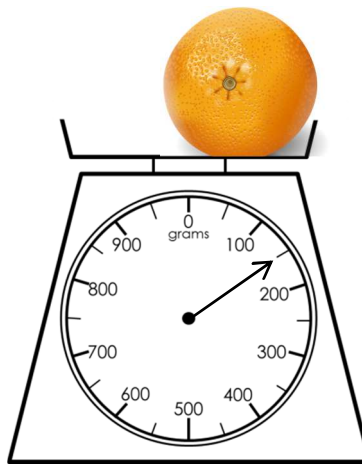

\_\_\_\_\_ g

Name: .....

Date: .....

### Reading Scales (grams).




Answers.



**100** g

**150** g

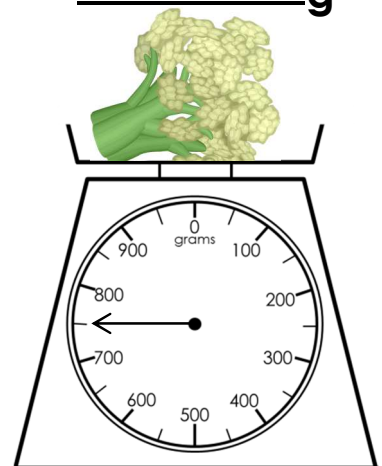
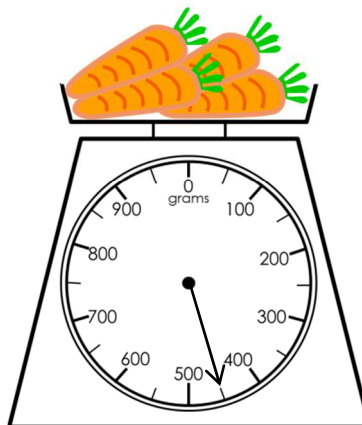

**50** g



**250** g

**400** g

**200** g



**900** g

**450** g

**750** g